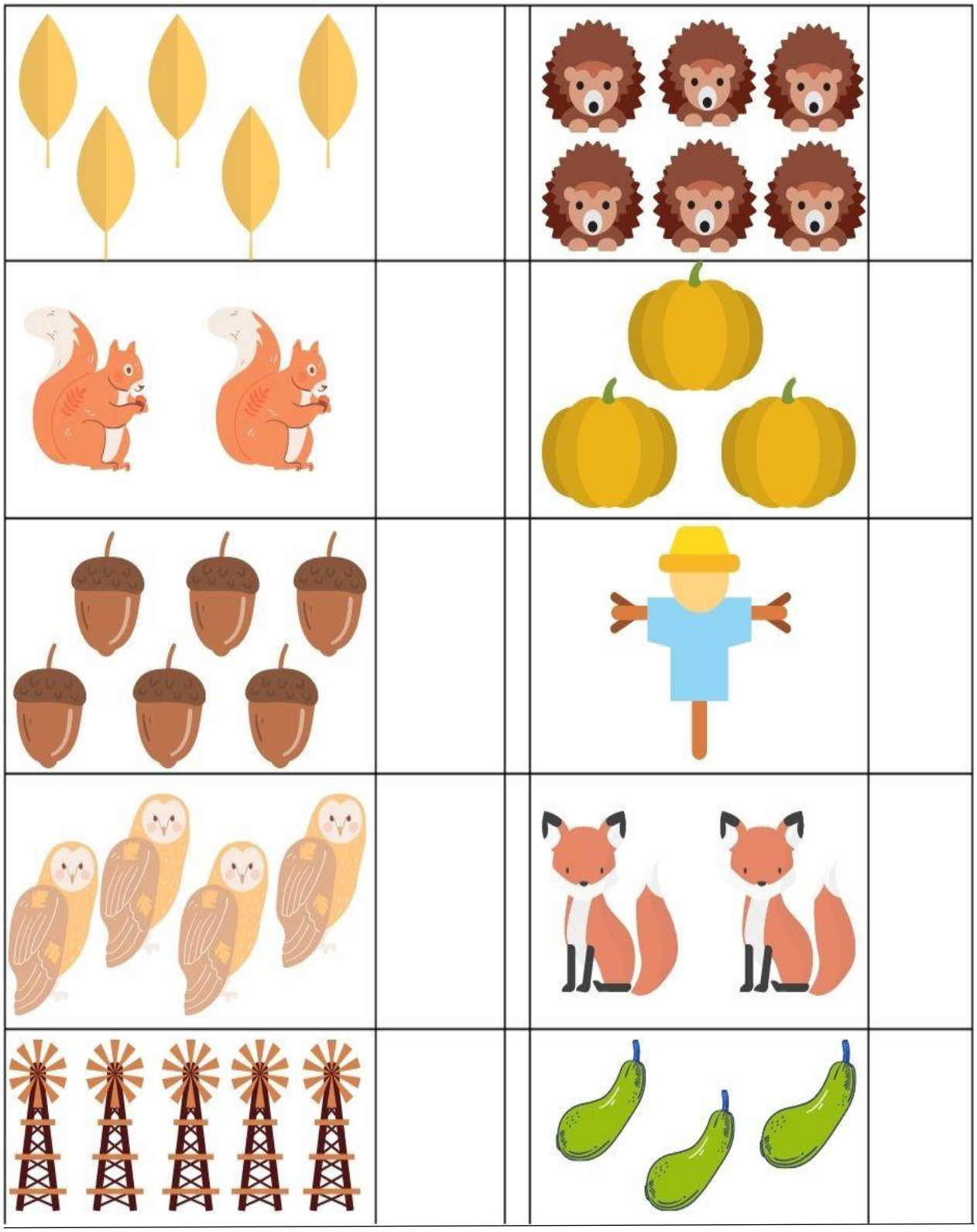

Count how many of each picture there is and then write the number in the box:

Fall Shape Counting